Worksheet 4: Tens and Ones Representative method

1. If 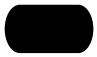 means tens and 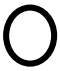 is ones, how will you show the following numbers?

- 34
- 18
- 26
- 15
- 8
- 31

2.

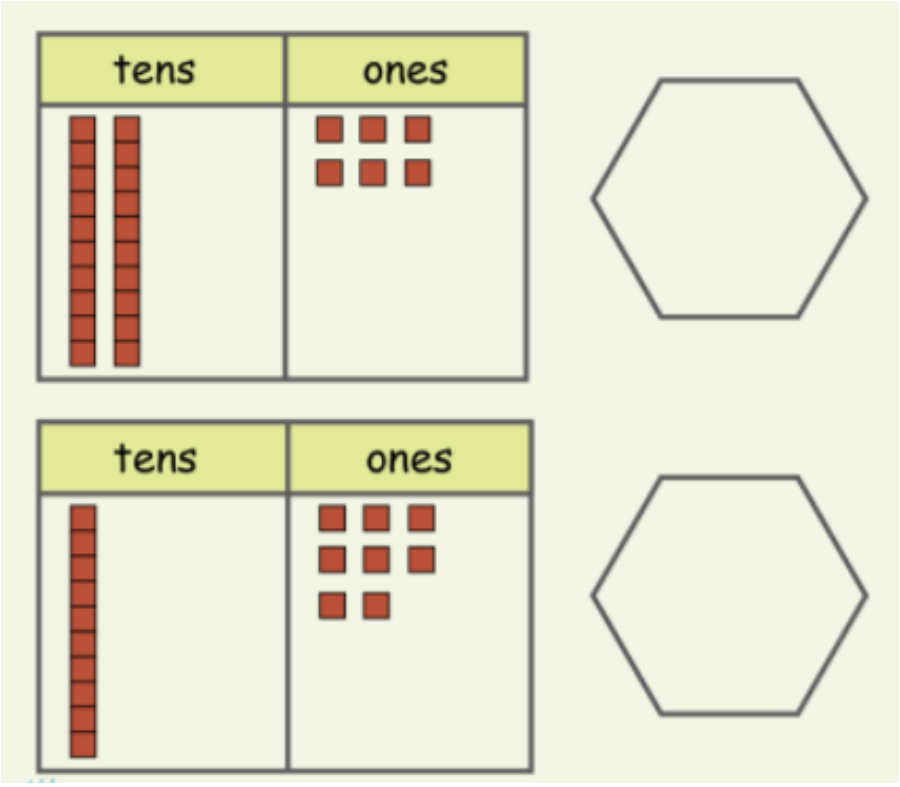

Write the number in the given box.